Names:

Section 10.5

1.

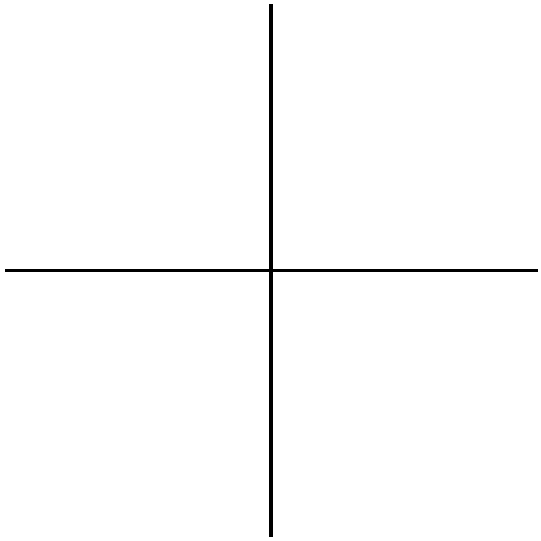

Graph $4x - 5y \geq 10$.

2.

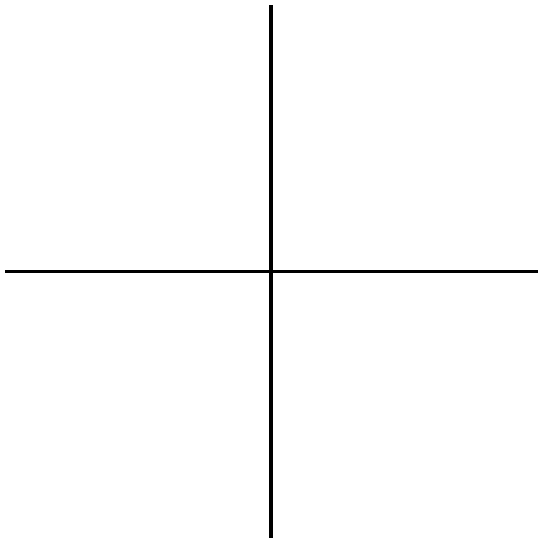

Graph $3x + 2y < 2$.

3.

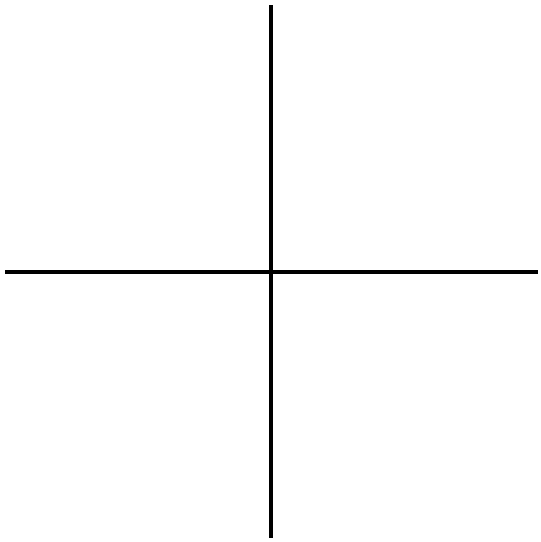

Graph $x > 5$.

4.

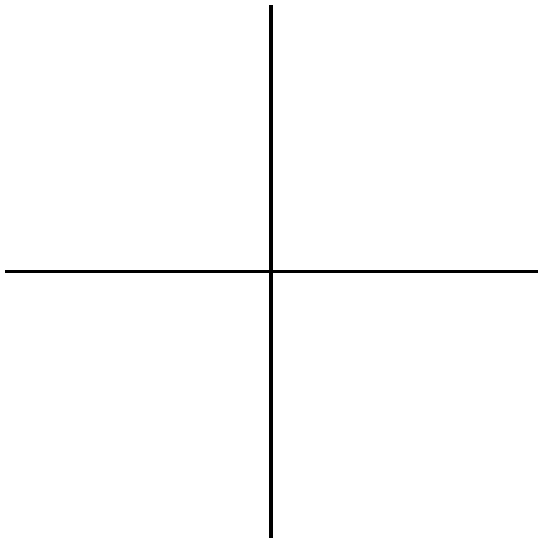

Graph $5x + 3y \geq 0$.

5. Solve $5(2 - x) \leq -8$. Write your answer in interval notation.